Maths Worksheet

Geometry Class VI

Q.1) Find the names and number of sides for the given polygons:

NAME	SIDES	POLYGON
	3	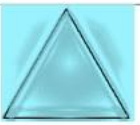
		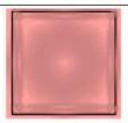
	5	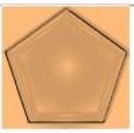
HEXAGON		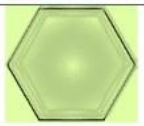
HEPTAGON		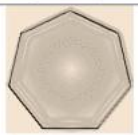

	8	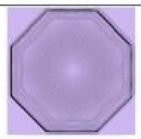
	9	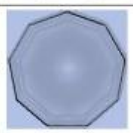
DECAGON		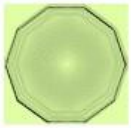
HENDECAGON		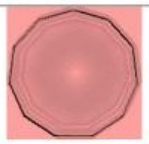
DODECAGON		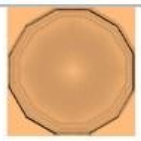

Q.2)

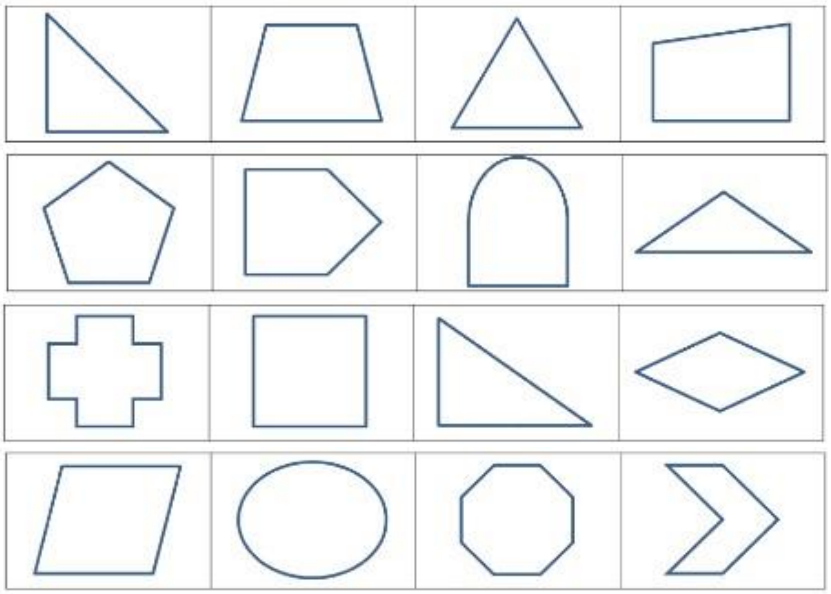

Identify the polygons by writing the letter 'P' inside the shape. Then, shade all the <u>irregular</u> <u>polygons</u> with a colour of your choice.

Sharva